Smartkeeda
The Question Bank

CLAT 2019
TEST SERIES PLAN
BY NLU & NUJS TOPPERS

35
FULL LENGTH
TESTS

₹1799
JOIN NOW

by
TestZone
INDIA'S LEAST PRICED TEST SERIES

- Brilliant Test Analysis
- Excellent Content
- Unmatched Explanations

JOIN NOW

Logical Reasoning Questions for CLAT Exam.

CLAT Reasoning Quiz 33

Directions: Read the questions carefully and choose the right answer.

1. Select the related words from the given alternatives.

Derby : Horse : : Kambala : ?

A. Cow B. Camel C. Buffalo D. Elephant

2. Find the odd letters from the given alternatives.

A. AE B. EJ C. JO D. OS

3. Find the missing term of the series.

25 , 36 , 29 , 32 ,33 , 28 , ?

A. 27 B. 32 C. 37 D. 24

4. Statement: A village is situated beside a national highway.
Many vehicles run on the highway.

Conclusions: I. Villagers face sound and air pollution.
II. Villages are connected with the cities.

A. Only I follows B. Only II follows C. Both I and II follow
D. Neither I nor II follows

5. Rina started walking 4m in North direction from point X, she took right and walked a distance of 10m, then she again took a right and walked 9m, after that she walked a distance of 22m in west direction and then stopped.

How far and in which direction is she from the starting point?

A. 12m, North B. 13m, South-west C. 11m, North D. 10m, South

6. Pointing to a man in the park, Aliya said," He is the uncle of my daughter's father's sister." How is Aliya related to that man?

A. Niece B. Daughter-in-law C. Aunt D. Daughter

SmartKeeda
The Question Bank

7. Five persons- J, K, L, M and N are standing in a row facing south. M is at one of the extreme ends adjacent to N. J is standing in the middle of the row. K is to the right of M and is not an immediate neighbour of J.

Which of the following pairs denote the persons at extreme ends?

A. M - J B. M - N C. L - M D. K – M

8. **Arrange the given words in a meaningful order and select the option indicating the correct order.**

1. Registration 2. Examination 3. Advertisement 4. Result 5. Selection

A. 31245 B. 23154 C. 32154 D. 42135

9. **Select the related letters from the given alternatives.**

NPR : OQS : : GIK : ?

A. LJH B. HJL C. JLN D. FHL

10. **If TOBACCO is coded as OQCYBET, then what is the code for 'PEACOCK'?**

A. KGOABEP B. KGPAAEP C. KGOAAEP D. KHOAAEP

SmartKeeda
The Question Bank

Correct Answers:

1	2	3	4	5	6	7	8	9	10
C	A	C	C	B	B	D	A	B	C

Explanations :

1. First one is the race of the second one.
The race of buffalo is called Kambala.
Hence option (C) is correct.

2. All others except option (A) represent pair comprising a vowel and a consonant, but in option A both letters are vowels.

Hence option (A) is correct.

3.

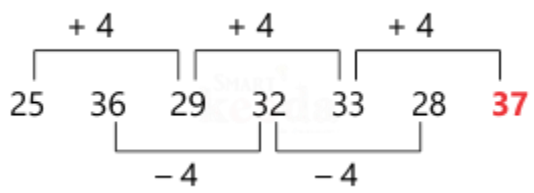

Hence option (C) is correct.

4. **Statement:** A village is situated beside a national highway. Many vehicles run on the highway.

Conclusions: I. Villagers face sound and air pollution.
II. Villages are connected with the cities.

If villages are situated beside a national highway, we can easily conclude that the villagers have to bear the sound and air pollution generated by the vehicles that run on this highway. Plus, if a highway is beside the villages, it's clear that villages are connected with cities.

Both C1 and C2 follow.

Option C is correct.

SmartKeeda
The Question Bank

5.

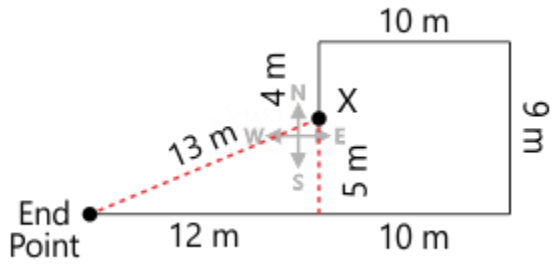

From the below image it is clear that Rina is 13m south-west from the starting point X.
Using Pythagoras theorem, we have calculated the distance as 13m.

Hence option (B) is correct.

6. Aliya's daughter's father means Aliya's husband. Thus Aliya's daughter's father's sister means Aliya's husband's sister.

Uncle of Aliya's husband's sister means Aliya's father-in-law.

Thus Aliya is related to that man as his daughter-in-law.

Hence option (B) is the correct answer.

7.

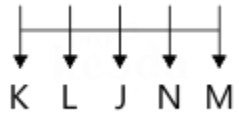

From the following image it is clear that M and K are standing at extreme ends.

Hence option (D) is correct.

8. The correct sequence is 31245

The sequence represents the recruitment process of various competitive exams.

First stage is "Advertisement", where the recruitment notification is advertised.

Then comes the "Registration" part, where willing candidates get register theirselves.

After Registration of candidates "Examination" takes place.

And then comes the "Result" of such examination.

Thereafter "Selection" took place.

Hence option (A) is correct.

9.

N P R
↓ ↓ ↓
+1+1+1
↓ ↓ ↓
O Q S

Similarly,

G I K
↓ ↓ ↓
+1+1+1
↓ ↓ ↓
H J L

Hence, option B is correct.

10.

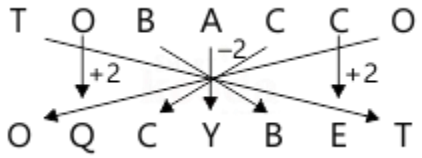

Similarly,

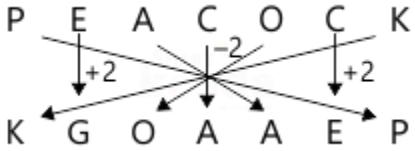

Hence, option C is correct.

SmartKeeda
The Question Bank

Smartkeeda
The Question Bank

CLAT 2019
TEST SERIES PLAN
BY NLU & NUJS TOPPERS

35
FULL LENGTH
TESTS

₹1799
JOIN NOW

by
TestZone
INDIA'S LEAST PRICED TEST SERIES

- Brilliant Test Analysis
- Excellent Content
- Unmatched Explanations

JOIN NOW